Unit 8 – Subtraction within 20

Count the sea-themed pictures, then subtract the number to find how many are left. *Sometimes, you might need to subtract the pictures from thenumber - look at the calculation carefully. Write the complete calculation in the space below*

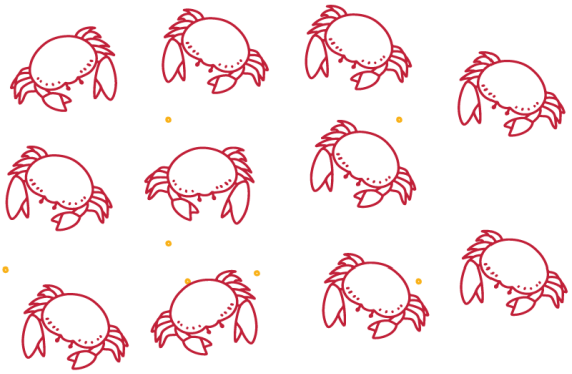

Example

- 7 = 4

11 - 7 = 4

1

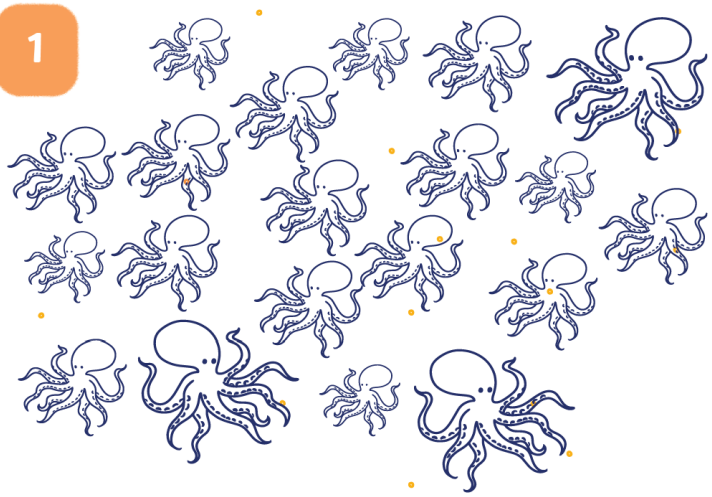

- 11 = ☐

☐ - ☐ = ☐

2

☐ = 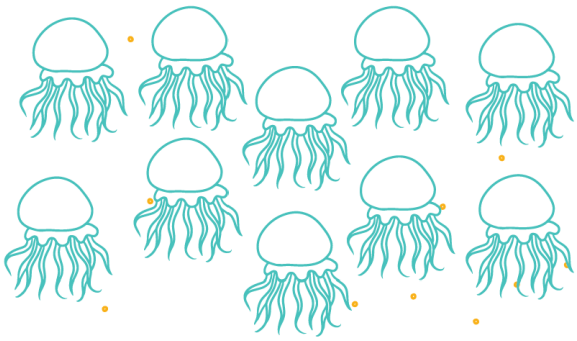 - 0

☐ = ☐ - ☐

3

16 - 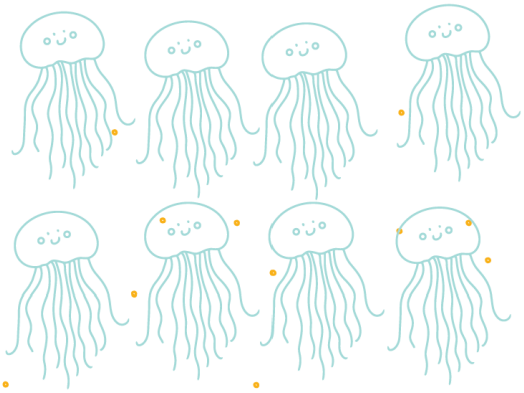 = ☐

☐ - ☐ = ☐

4

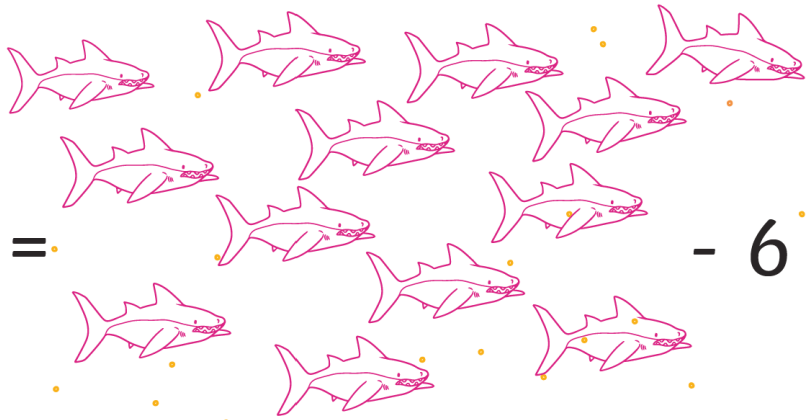

= - 6

= -

5

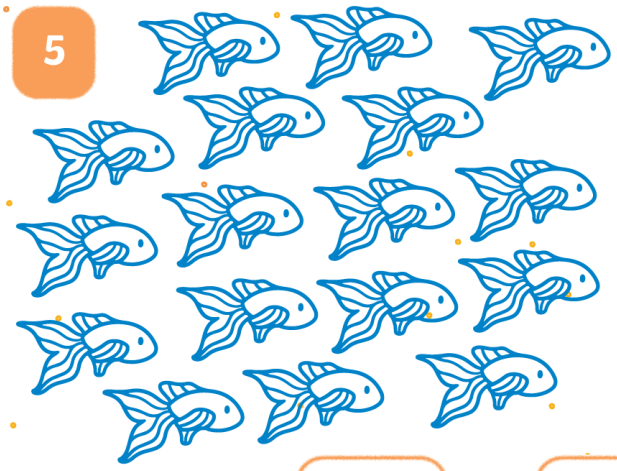

- 12 =

- =