YEAR 1 - Unit 5 – PLANTS AND SEASONS

MODEL QUESTION PAPER

1.

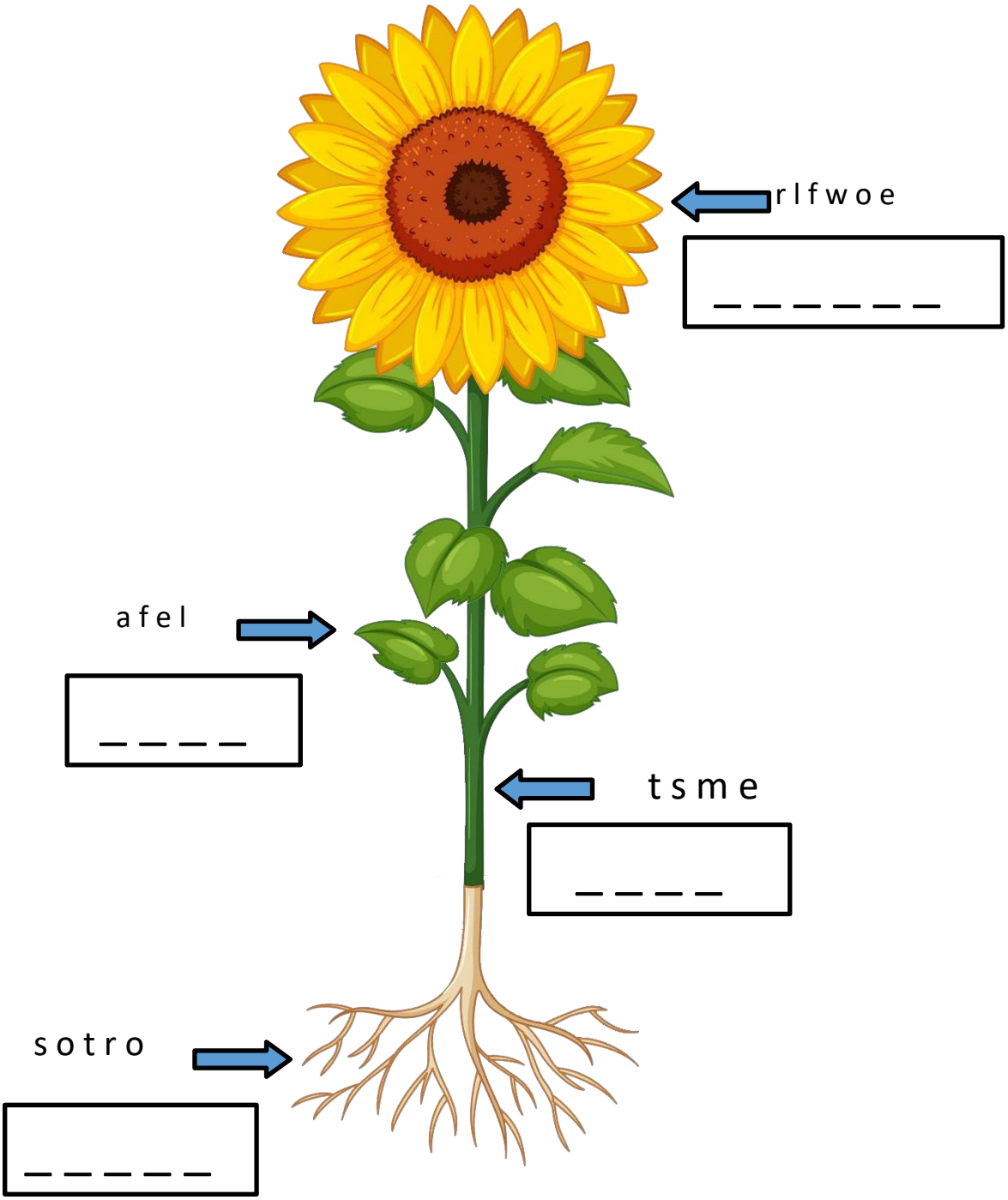

Unscramble the letters to name the different parts of a plant.

2.

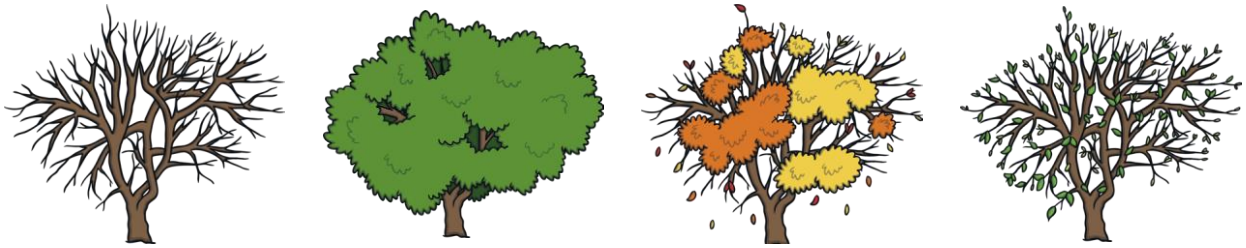

A tree that looks different in each season is called a deciduous tree.Draw a line from each tree to the season it belongs to.

spring	summer	autumn	winter

3.

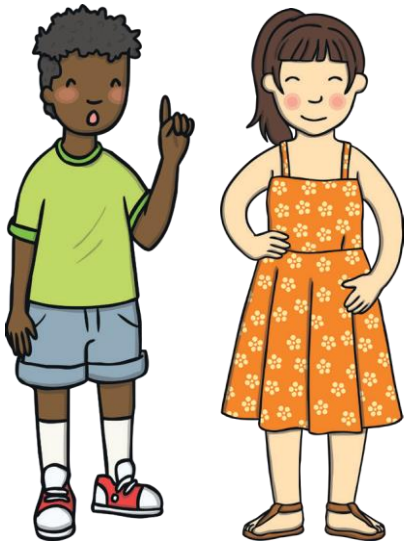

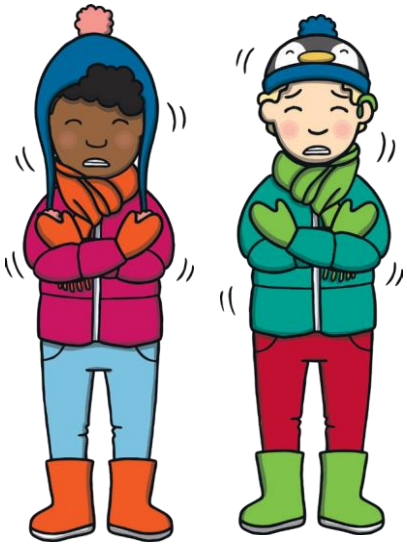

The weather changes across the seasons. In which seasons wouldyou most likely expect to wear the following clothes?

4.Fill in the gaps and match the sentences to pictures.

weather vane	**barometer**
thermometer	**rain gauge**

A _____ shows the wind direction.

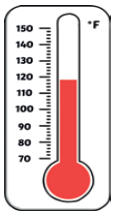

A t_____ shows temperature.

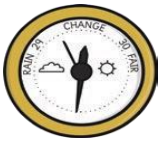

A r_____ shows how much it rained.

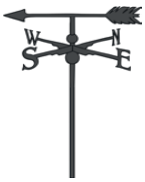

A b_____ measures the air pressure.

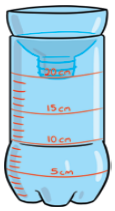

5. Tick the sentences that are **true**.

- [ ] Thermometers and rain gauges can help usto measure and record the weather.
- [ ] Weather forecasts don’t help to predict future weather.
- [ ] This weather symbol means snow.

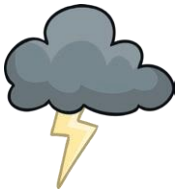

- [ ] This symbol means rain.

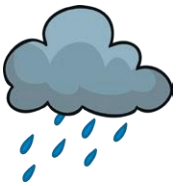

- [ ] This symbol means there will be sunny and cloudy weather at the same time.

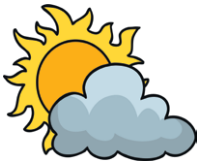

Answers

1.

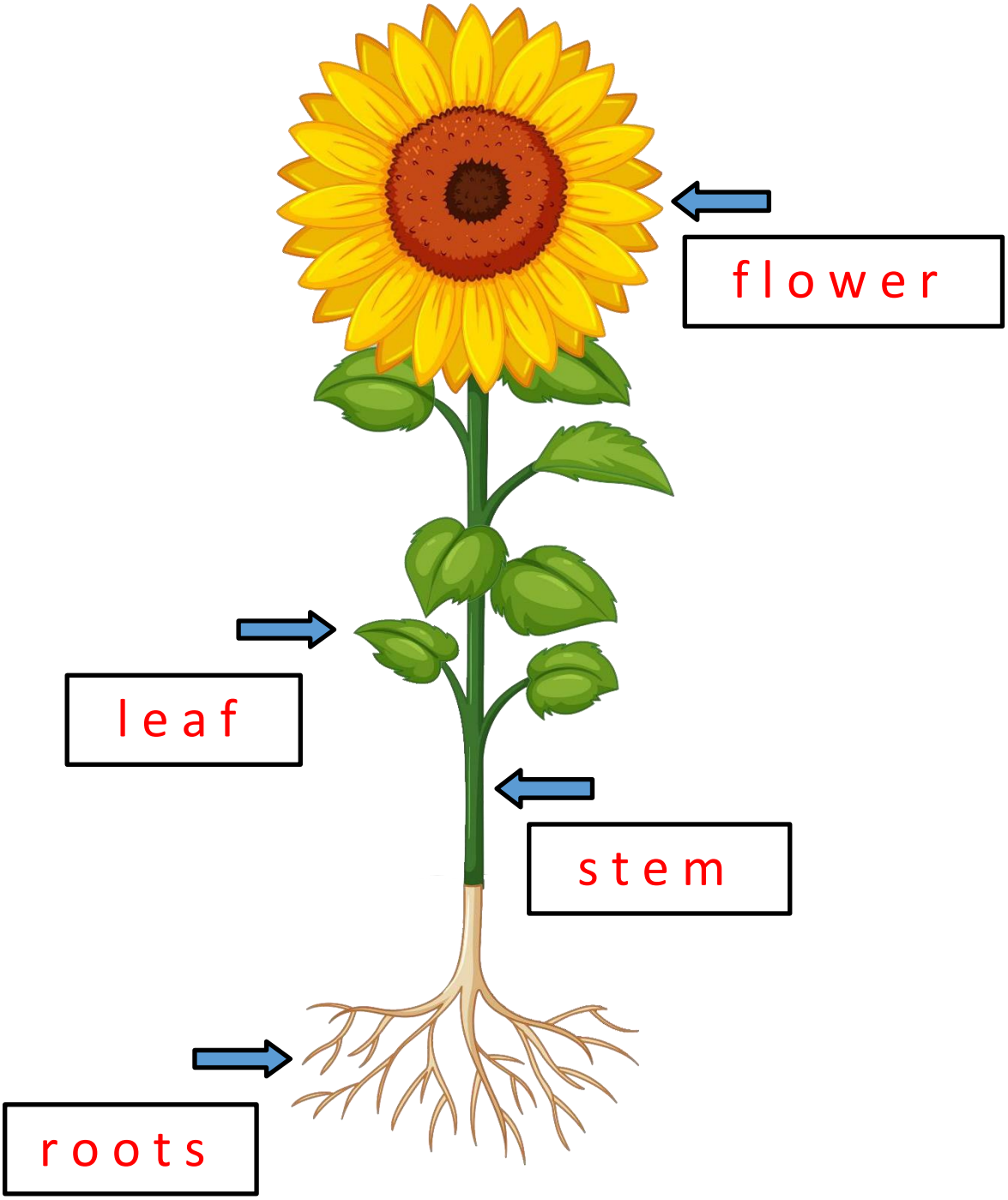

2.

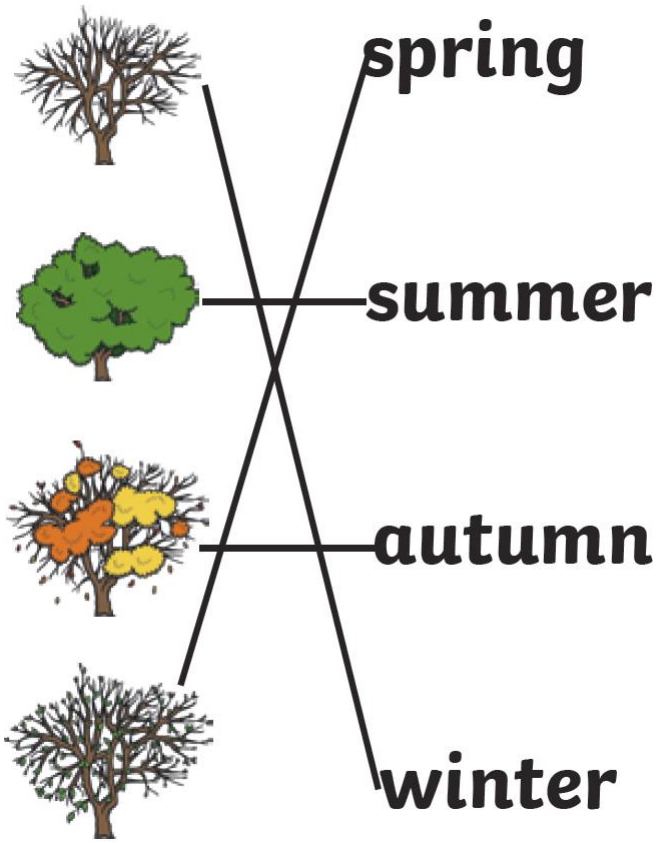

A tree that looks different in each season is called a deciduous tree.
Draw a line from each tree to the season it belongs to.

3. The weather changes across the seasons. In which seasons wouldyou most likely expect to wear the following clothes?

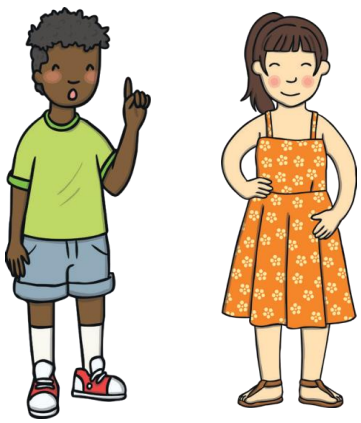

SUMMER

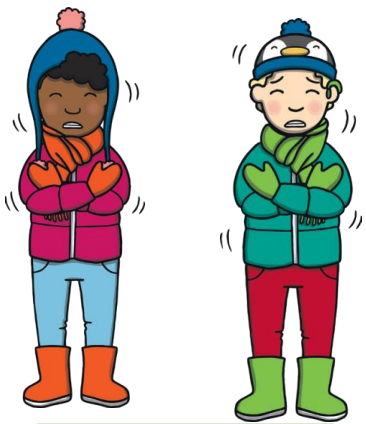

WINTER

4.

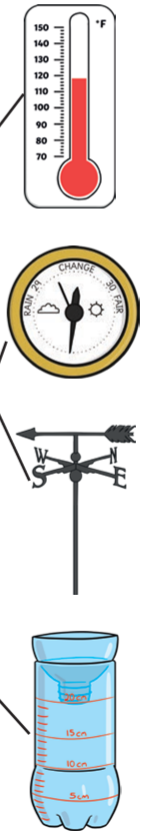

Fill in the gaps and match the sentences to the pictures.

weather vane	**barometer**
thermometer	**rain gauge**

A **weather vane** shows the wind direction.

A **thermometer** shows the temperature.

A **rain gauge** shows how much it has rained.

A **barometer** measures the air pressure.

5. Tick the sentences that are true.

Tick the sentences that are **true**.

- [x] Thermometers and rain gauges can help us to measure and record the weather.
- [ ] Weather forecasts don't help to predict future weather.
- [ ] This weather symbol means snow. 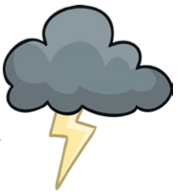
- [x] This symbol means rain. 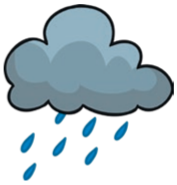
- [x] This symbol means there will be sunny and cloudy weather at the same time. 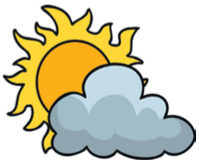